Counting Edges and Vertices

Grade 2 Geometry Worksheet

Fill in the following table.

Shape	Name	Number of Sides	Number of Vertices
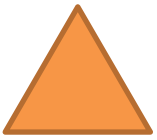	Triangle		
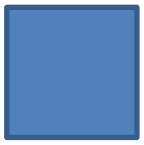	Square		
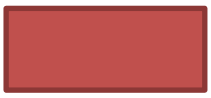	Rectangle		
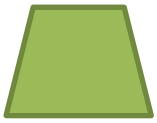	Trapezoid		
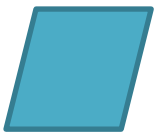	Parallelogram		
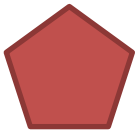	Pentagon		
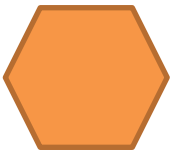	Hexagon		