Faces, Edges and Vertices of 3-D Shapes

Grade 2 Geometry Worksheet

Fill in the following table.

Shape	Name	Number of Faces	Number of Edges	Number of Vertices
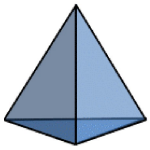	Triangular Pyramid			
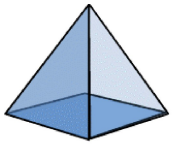	Square Pyramid			
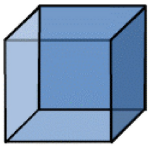	Cube			
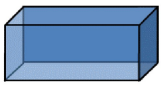	Cuboid			
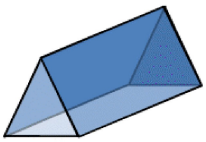	Triangular Prism			
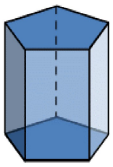	Pentagonal Prism			
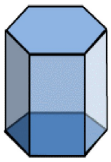	Hexagonal Prism			